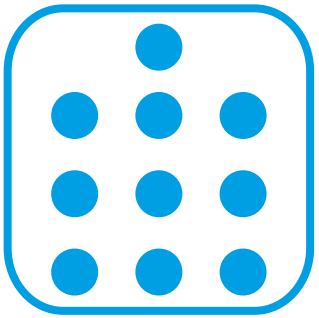

10

FAI COME NELL'ESEMPIO: UNISCI I DADI A DUE A DUE PER OTTENERE 10 PUNTINI.

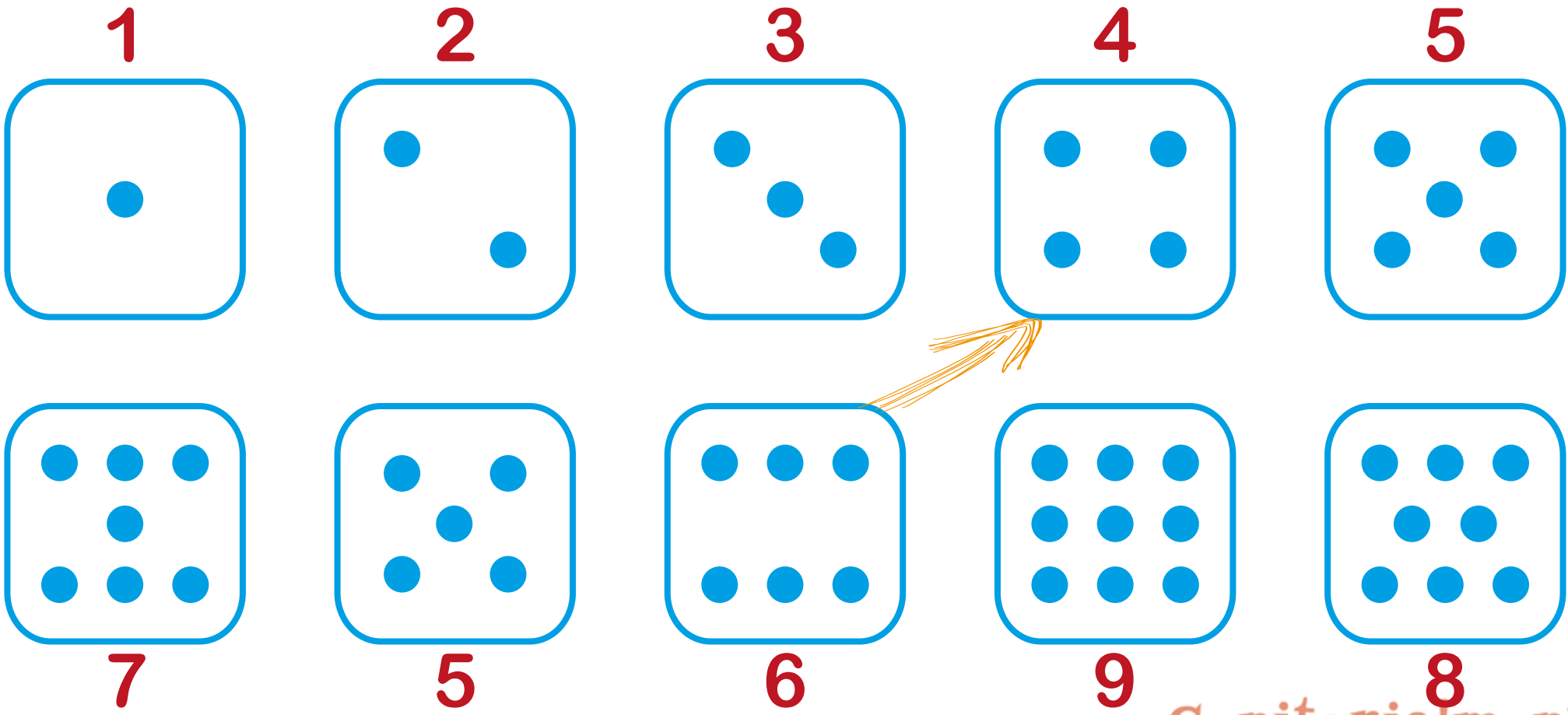

Genitorialmente