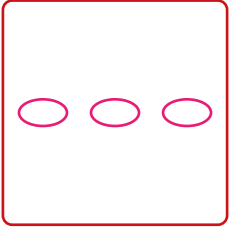
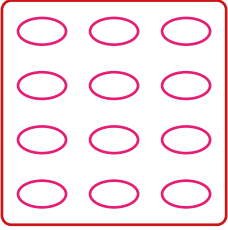
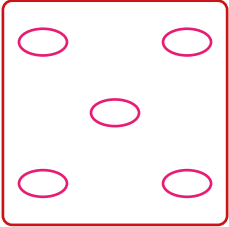

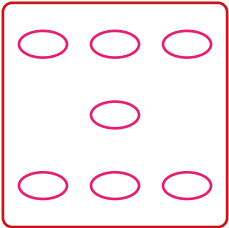



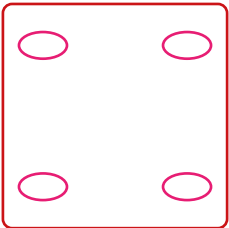

# Segui l'esempio e calcola il quadruplo





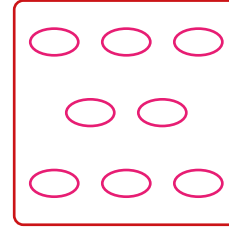

  $\xrightarrow{\text{II Quadruplo}}$   =  $3 \times 4 = 12$



  $\xrightarrow{\text{II Quadruplo}}$   = ... X ... = ...

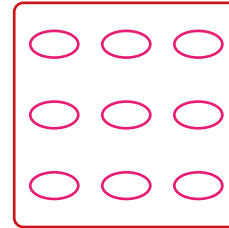

  $\xrightarrow{\text{II Quadruplo}}$   = ... X ... = ...

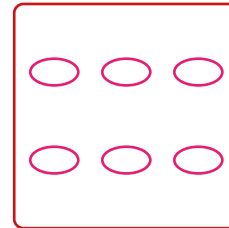

  $\xrightarrow{\text{II Quadruplo}}$   = ... X ... = ...

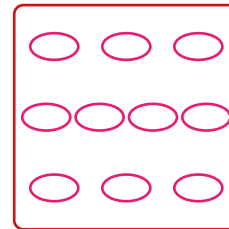

  $\xrightarrow{\text{II Quadruplo}}$   = ... X ... = ...

  $\xrightarrow{\text{II Quadruplo}}$   = ... X ... = ...

  $\xrightarrow{\text{II Quadruplo}}$   = ... X ... = ...

  $\xrightarrow{\text{II Quadruplo}}$   = ... X ... = ...

  $\xrightarrow{\text{II Quadruplo}}$   = ... X ... = ...

  $\xrightarrow{\text{II Quadruplo}}$   = ... X ... = ...