CANCELLA LE PALLINE CHE DEVI TOGLIERE ED ESEGUI LA SOTTRAZIONE COME NELL'ESEMPIO

Genitorialmente

9 - 3 = 6

5 - 2 = ☐

8 - 5 = ☐

4 - 3 = ☐

3 - 0 = ☐

9 - 6 = ☐

6 - 4 = ☐

8 - 8 = ☐

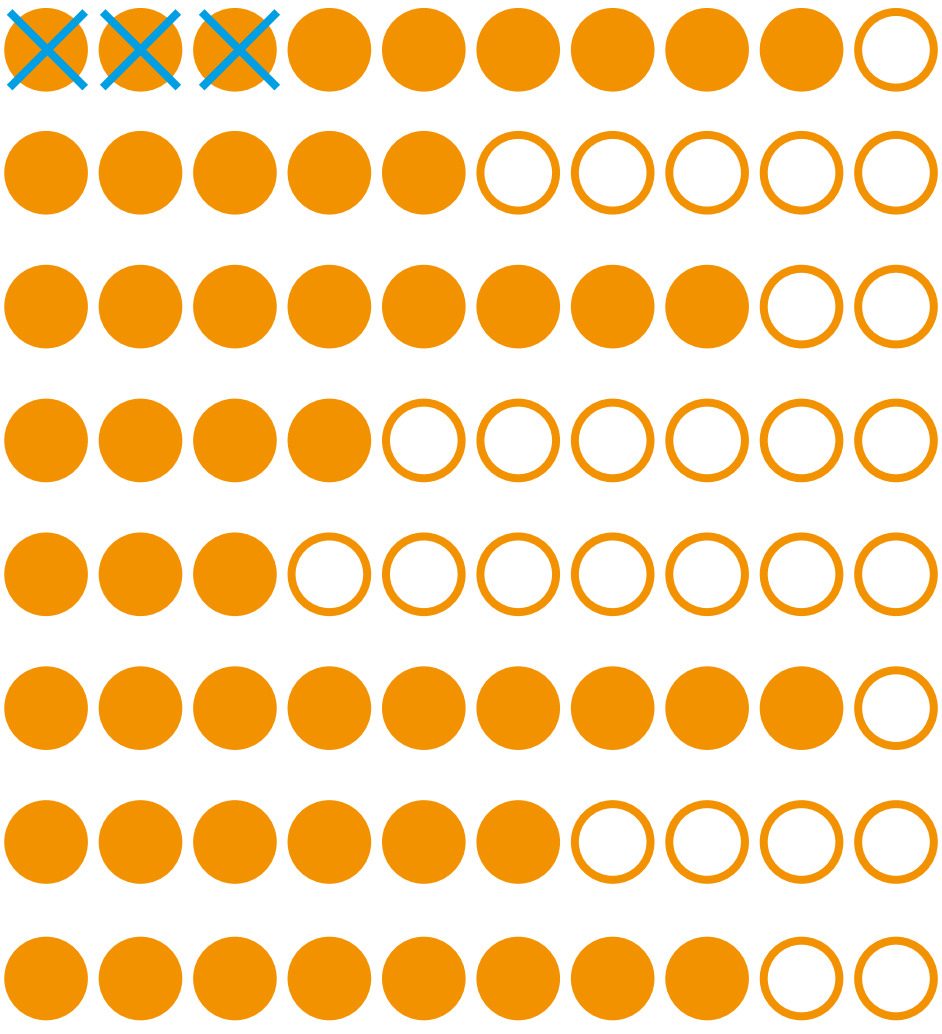

GUARDA L'ESEMPIO ED ESEGUI LA SOTTRAZIONE

−	5
9	4

−	6
7	

−	5
5	

−	7
8	

−	1
3	

−	3
6	

−	4
8	

−	0
10	